NAME _____ DATE _____

FOUNDATION OF MULTIPLICATION/DIVISION

Use manipulation to create equal groups.

1)

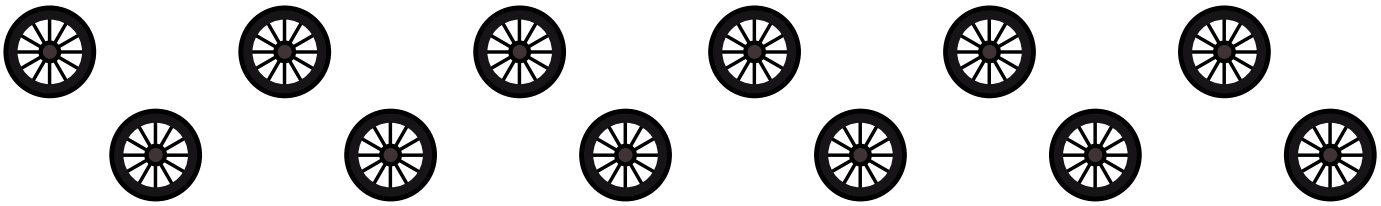

Re - draw 12 wheels into 3 equal groups.

Solution:

3 groups of ___ wheels.

---

2)

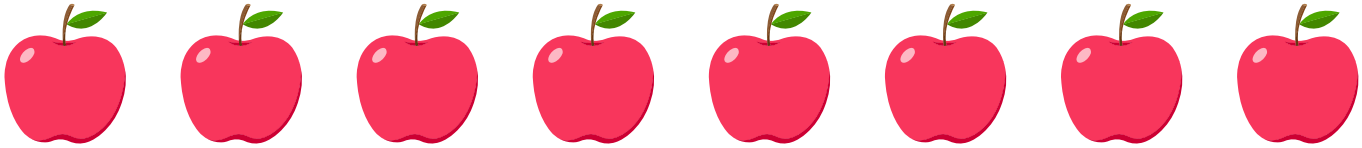

Re - draw the apples to make each of the 4 groups have an equal amount.

Solution:

4 groups of ___ apples = ___ apples.

edubuzzkids.com © 2015. All Rights Reserved.